Snowflake Graph

by

_____

Big Snowflakes								
	1	2	3	4	5	6	7	8
Medium Snowflakes								
	1	2	3	4	5	6	7	8
Small Snowflakes								
	1	2	3	4	5	6	7	8

How many snowflakes in all? _____

CreativePreschoolResources.com